LA VILLE ROMAINE ET SES BÂTIMENTS

http://education.francetv.fr/serious-game/cite-romaine-o1711

Indique le nom des bâtiments romains représentés ci-dessous :

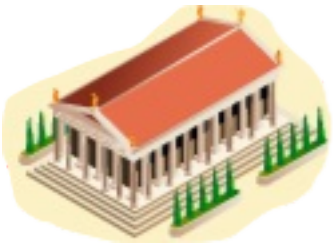

……

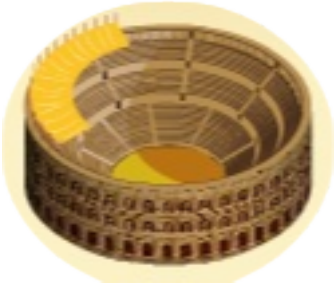

……

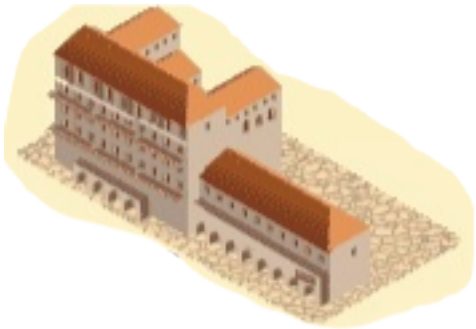

……

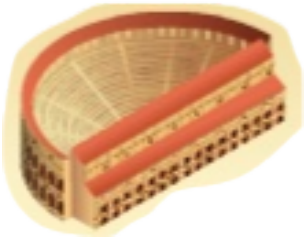

……

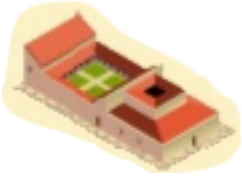

……

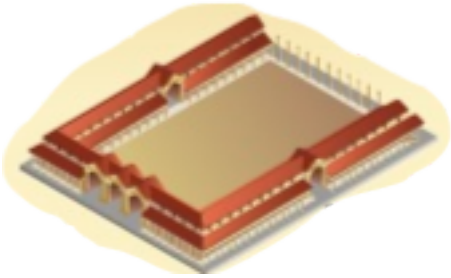

……

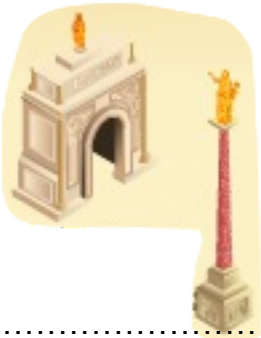

……

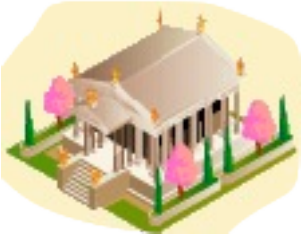

……

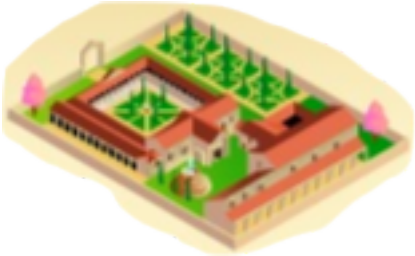

……

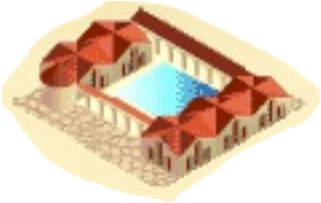

……

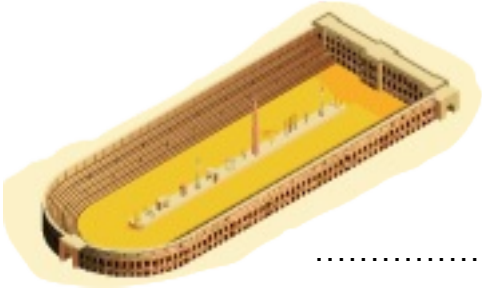

……

CONSTRUCTION	A QUOI ELLE SERVAIT ?
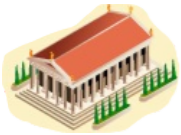	
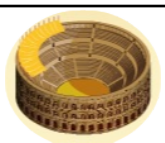	
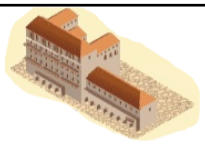	
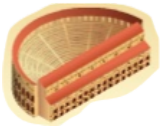	
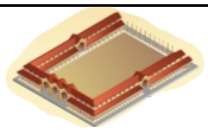	
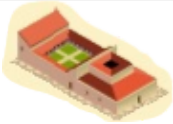	
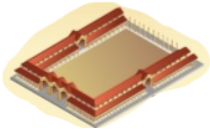	
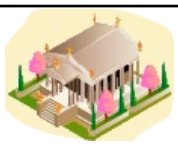	
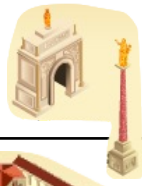	
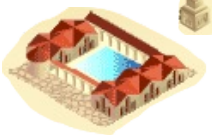	
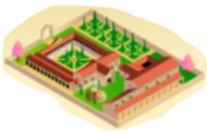	
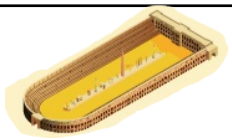	